CE1-ACP12-fiche-élèves**-tableau à compléter

Écriture mathématique	Schéma	Texte du problème	Calcul	Réponse au problème
40 + 26 = ?	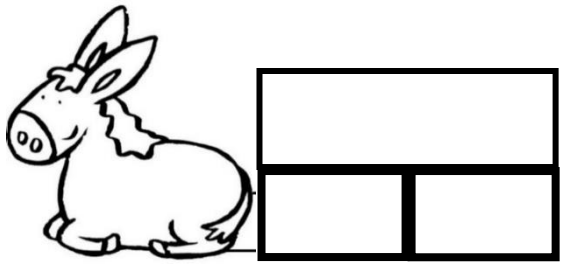		? = …	
	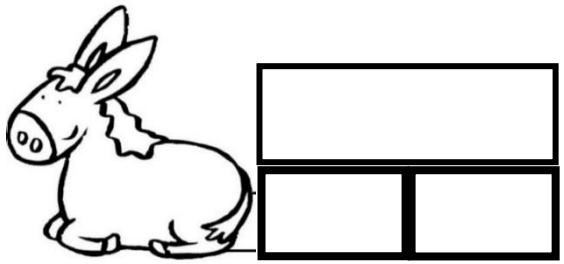		Car ……	
	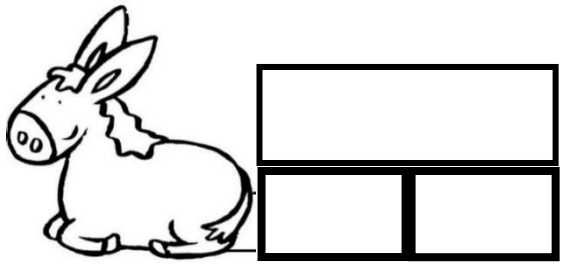			

CE1-ACP12-fiche-élèves**-tableau à compléter-suite

26 + ? = 40	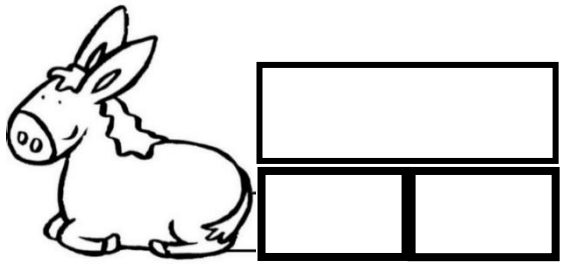		? = … Car …….	
	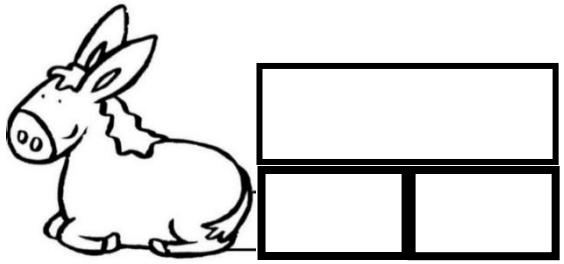			
	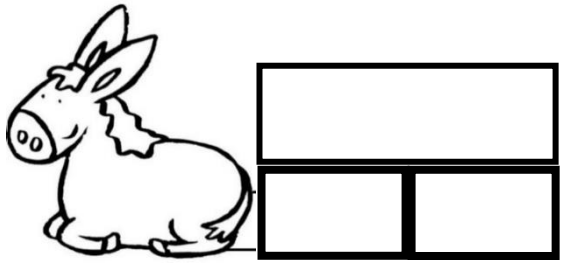			