CE1-ACP12-fiche-élèves*-tableau à compléter

Écriture mathématique	Schéma	Texte du problème	Calcul	Réponse au problème
40 + 26 = ?	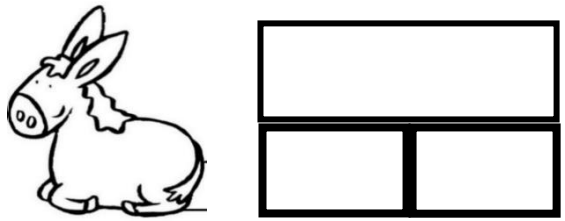		? = … Car ……	
	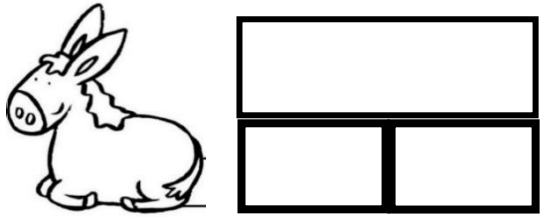			
26 + ? = 40	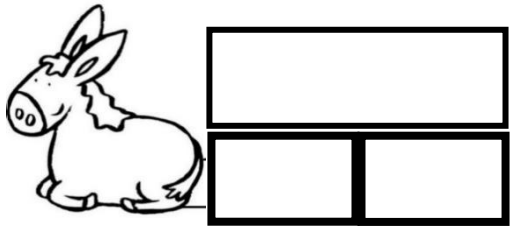		? = … Car …….	
	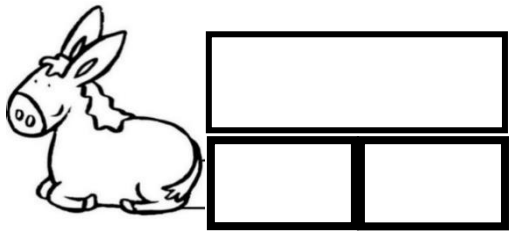			